Příklad 1

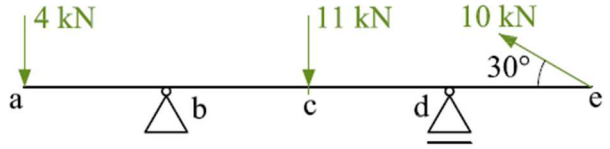

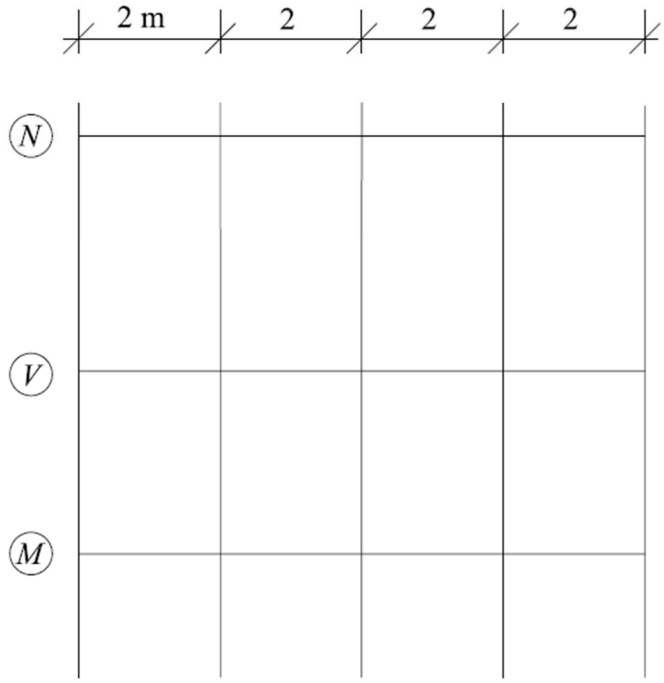

Vykreslete průběhy vnitřních sil.

Příklad 2

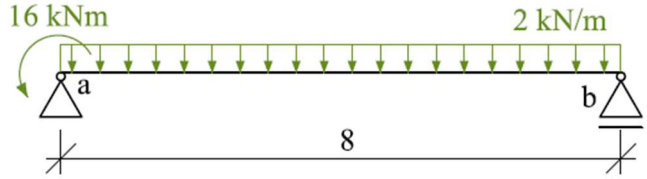

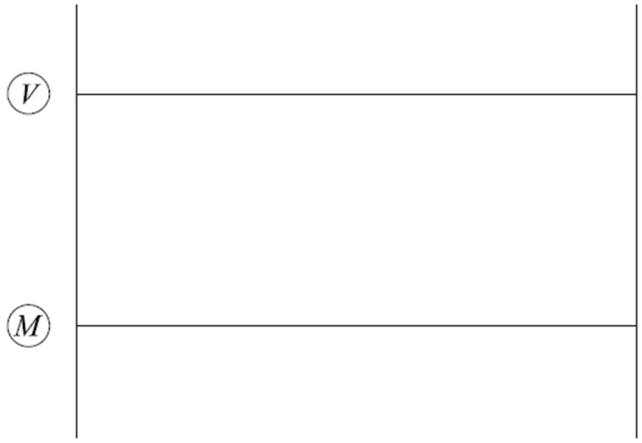

Vykreslete průběhy vnitřních sil.

Příklad 3

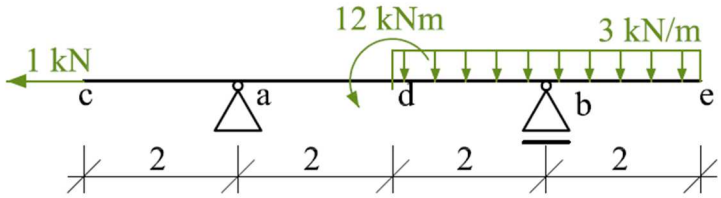

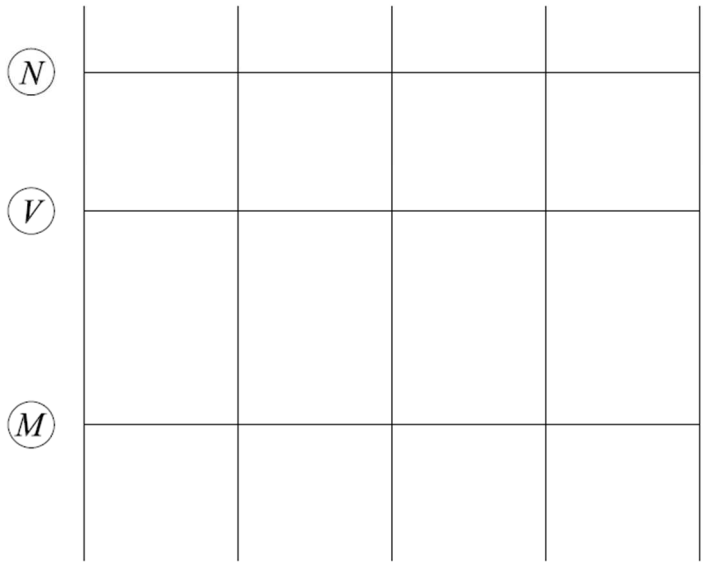

Vykreslete průběhy vnitřních sil.